2nd Grade Measurement and Data- Work with time and money, Standard 7, Pre Test 1

Tell and write time from analog and digital clocks to the nearest five minutes, using a.m. and p.m.

Multiple Choice

Identify the choice that best completes the statement or answers the question.

1.

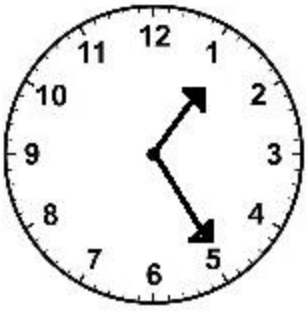

What time is it?

If you saw this time when you got up in the morning, what time would it be?

a. 1:05 a.m.
b. 1:25 a.m.
c. 1:25 p.m.
d. 1:50 a.m.

2.

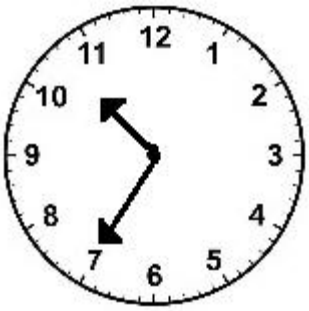

If you have not had lunch yet, what time would it be?

a. 7:53 a.m.
b. 7:53 p.m.
c. 10:70 p.m.
d. 10:35 a.m.

3.

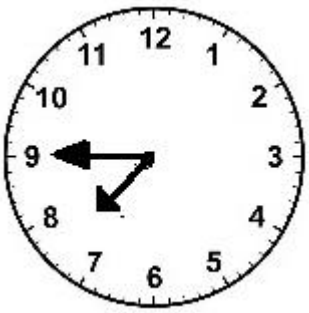

If you look at the clock just before you go to bed, what time would it be?

a. 7:45 p.m.
b. 7:09 p.m.
c. 9:37 p.m.
d. 10:05 a.m.

4.

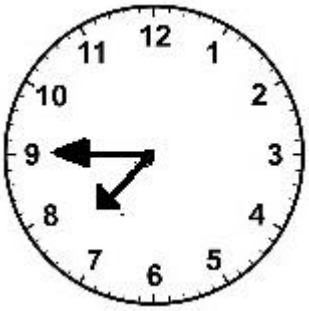

If you look at the clock just before you go to bed and then add 12 hours, what time would it be?

a. 7:45 p.m.
b. 7:09 p.m.
c. 9:37 p.m.
d. 7:45 a.m.

5.

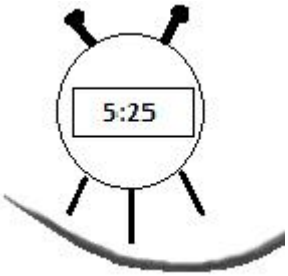

Which clock below matches the time on the alarm clock above?

a.

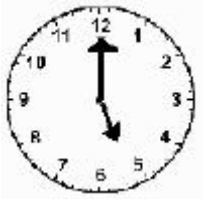

c.

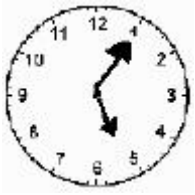

b.

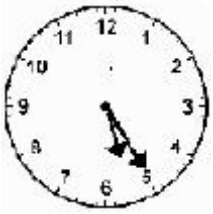

d.

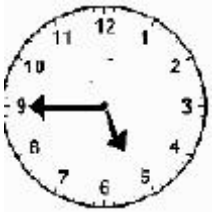

6.

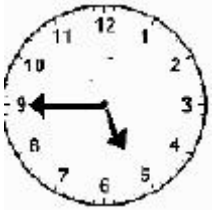

Which clock below matches the time on the alarm clock above?

a. 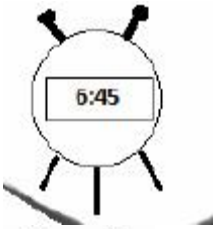

c. 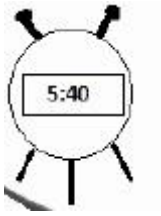

b. 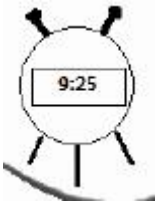

d. 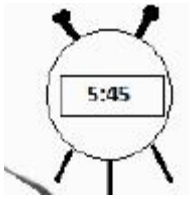

Answer 1: B
Answer 2: D
Answer 3: A
Answer 4: D
Answer 5: B
Answer 6: D