3.MD.1.-Test1B Tell and write time to the nearest minute and measure time

Multiple Choice

Identify the choice that best completes the statement or answers the question.

1.

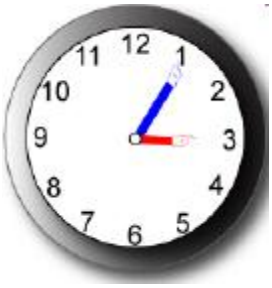

What time is shown on the clock?

a. 3:05
b. 4:05
c. 3:03
d. 2:05

2.

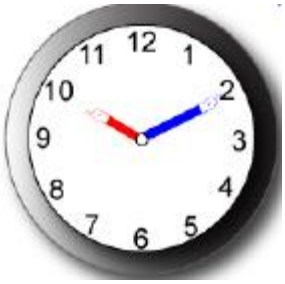

What time was it 5 minutes earlier than the time shown on the clock?

a. 9:10
b. 9:05
c. 10:05
d. 10:10

3.

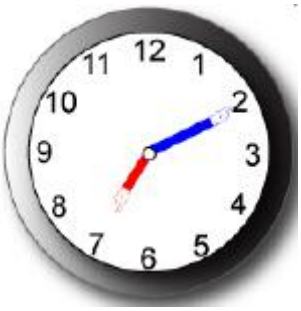

What time will it be in 10 minutes from the time shown on the clock?

a. 7:20
b. 8:10
c. 7:10
d. 8:20

4.

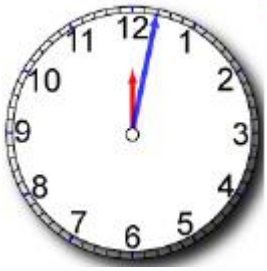

What time is shown on the clock?

a. 11:02
b. 12:05
c. 12:02
d. 1:02

5.

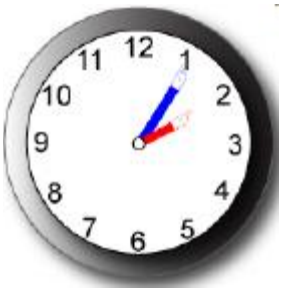

What time was it 5 minutes earlier then the time shown on the clock?

a. 2:15
b. 2:00
c. 2:10
d. 2:05

6.

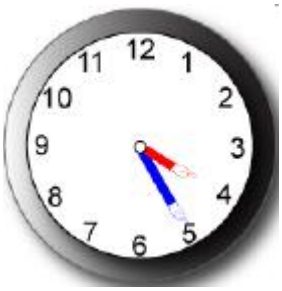

What time was it 5 minutes earlier from the time shown on the clock?

a. 3:25
b. 4:25
c. 4:20
d. 3:20

7.

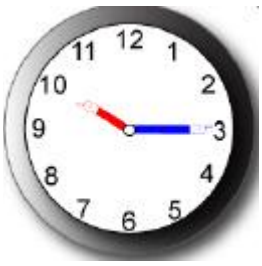

What time will it be in 10 minutes from the time shown on the clock?

a. 10:25
b. 10:15
c. 10:00
d. 10:05

8.

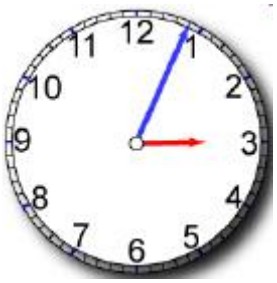

What time is shown on the clock?

a. 3:05
b. 3:03
c. 3:06
d. 3:04

9.

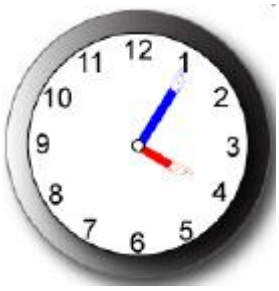

What time will it be in 10 minutes from the time shown on the clock?

a. 4:05
b. 4:15
c. 4:00
d. 4:20

10.

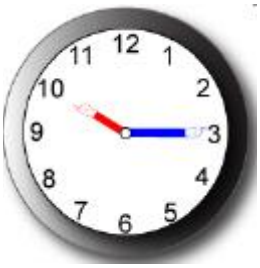

What time will it be in 30 minutes from the time shown on the clock?

a. 10:30
b. 10:15
c. 10:00
d. 10:45

Answer 1: A
Answer 2: C
Answer 3: A
Answer 4: C
Answer 5: B
Answer 6: C
Answer 7: A
Answer 8: D
Answer 9: B
Answer 10: D