6.G.A.2 - Volume

Completion
Complete each statement.

1.

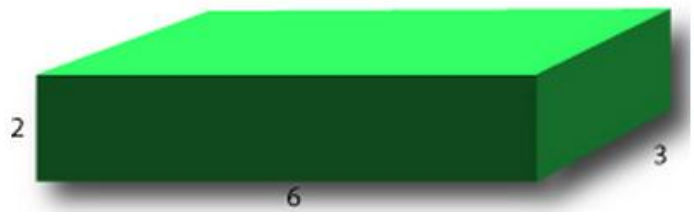

Find the volume of the following diagram:

_____

2.

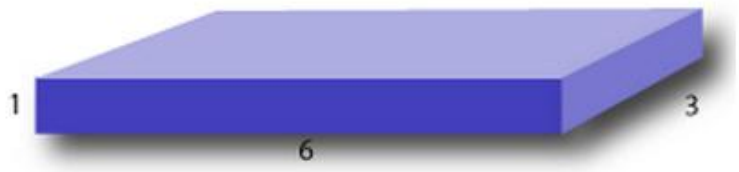

Find the Volume of the following:

_____

3.

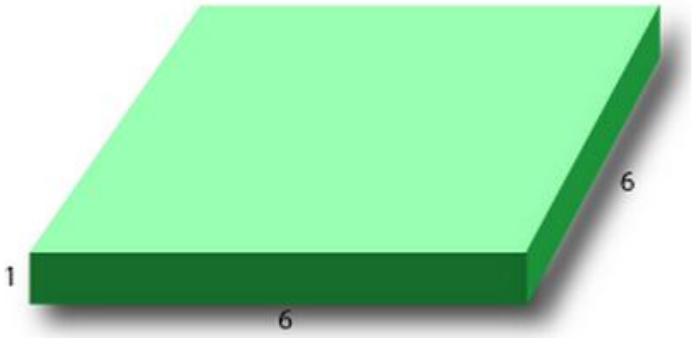

Find the Volume of the following:

_____

4.

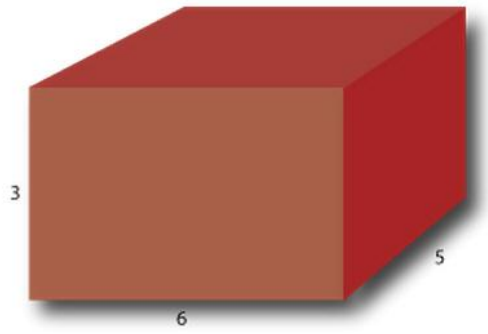

Find the Volume of the following:

_____

5.

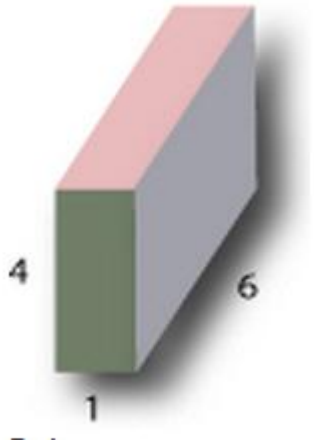

Find the Volume of the following:

_____

6.

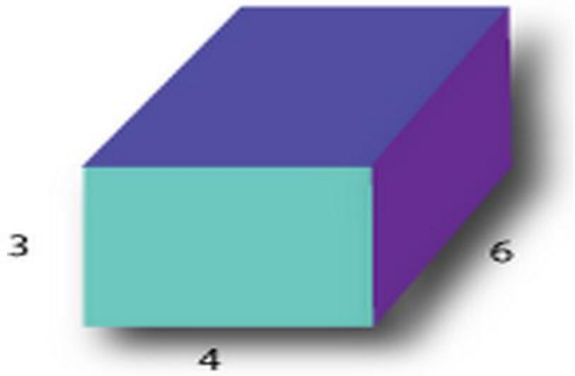

Find the Volume of the following:

_____

7.

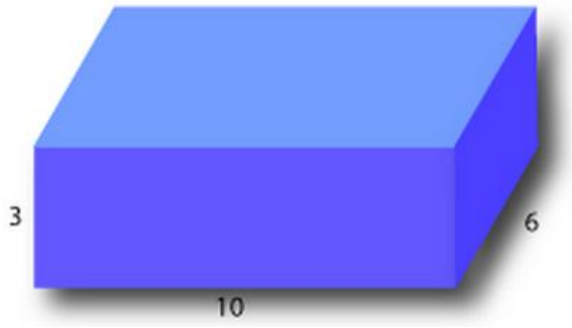

Find the Volume of the following:

_____

8.

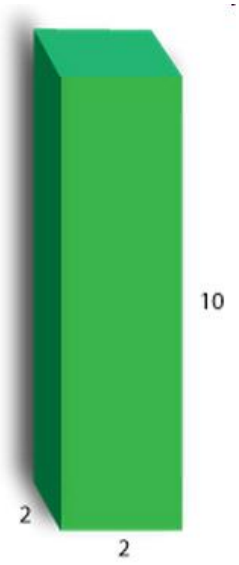

Find the Volume of the following:

_____

9.

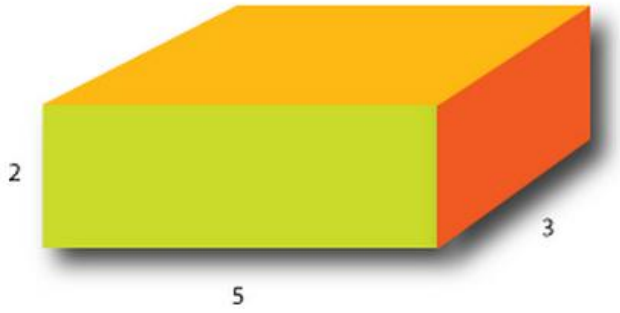

Find the Volume of the following:

_____

10.

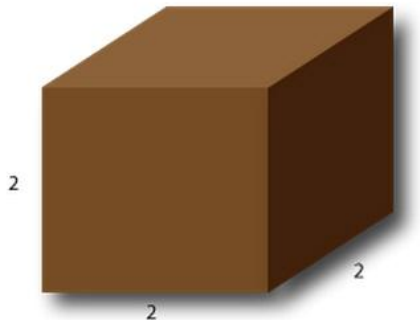

Find the Volume of the following:

Answer 1: 36
Answer 2: 18
Answer 3: 36
Answer 4: 90
Answer 5: 24
Answer 6: 72
Answer 7: 180
Answer 8: 40
Answer 9: 30
Answer 10: 8