Name : _____ Score : _____

Teacher : _____ Date : _____

Name the relationship: complementary, linear pair, vertical, or adjacent.

1)

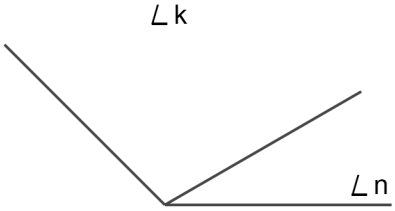

_____

2)

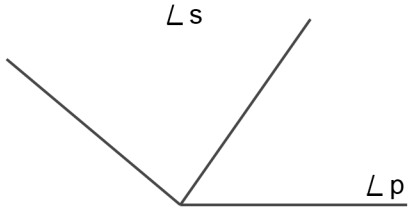

_____

3)

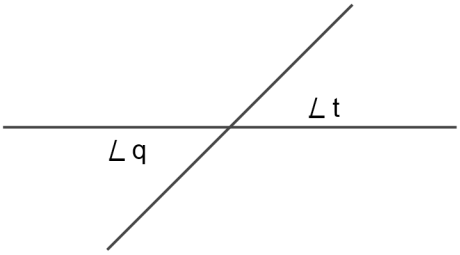

_____

4)

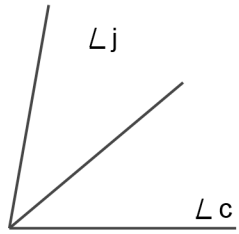

_____

5)

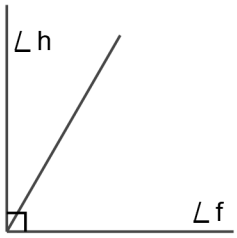

_____

6)

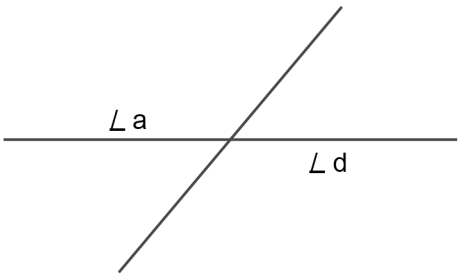

_____

7)

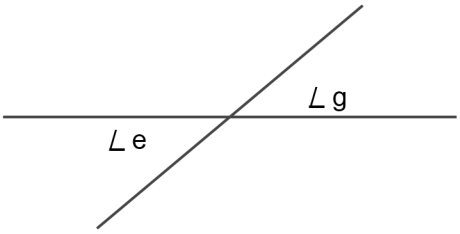

_____

8)

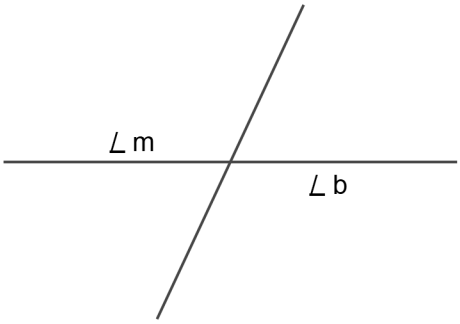

_____

Name : _____ Score : _____

Teacher : _____ Date : _____

Name the relationship: complementary, linear pair, vertical, or adjacent.

1)

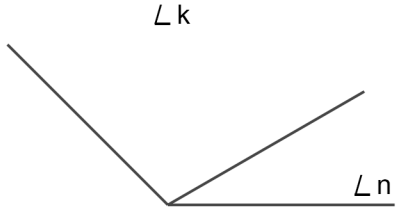

Adjacent

2)

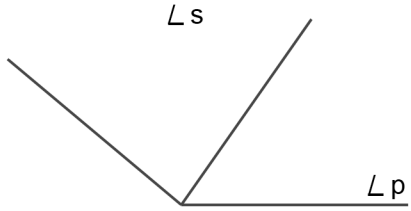

Adjacent

3)

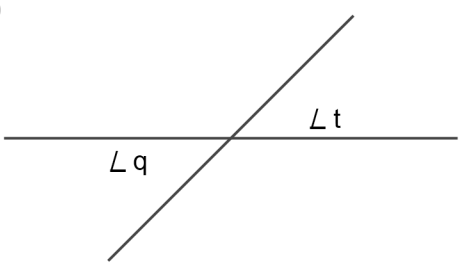

Vertical

4)

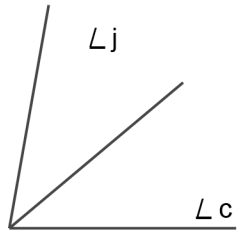

Adjacent

5)

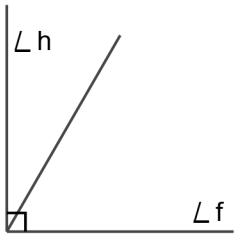

Complementary

6)

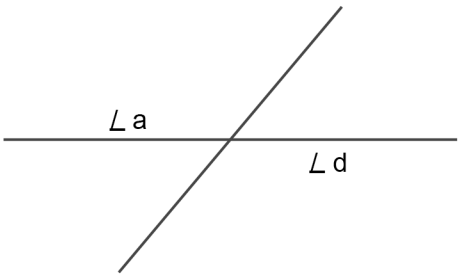

Vertical

7)

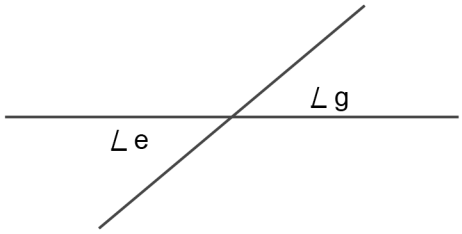

Vertical

8)

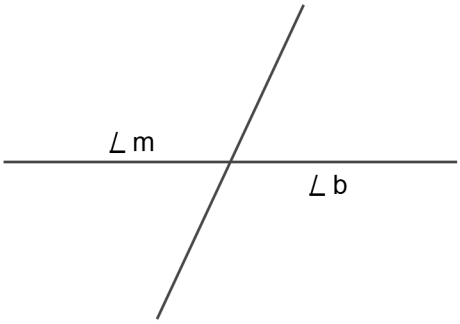

Vertical