Name _____ Date _____

Circle 2 parts you see. Make a number bond to match.

1.

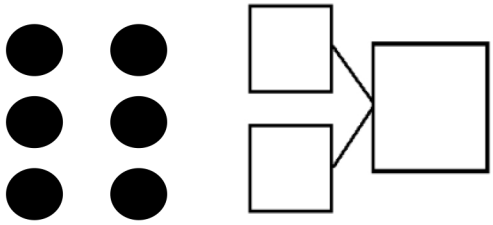

2.

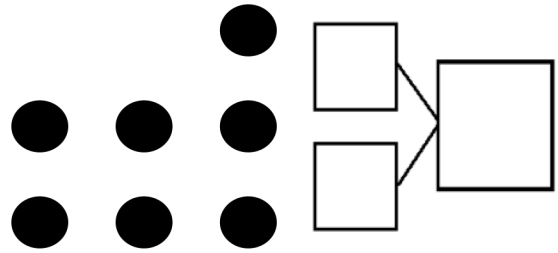

3.

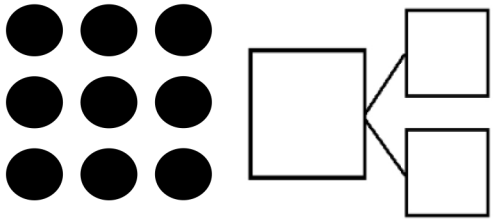

4.

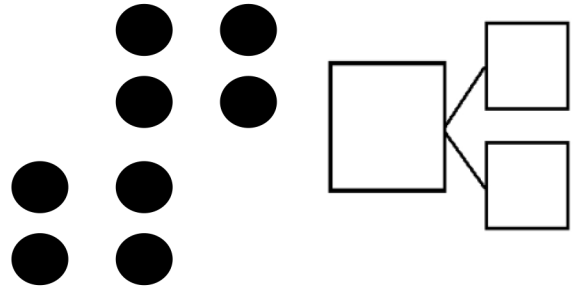

5.

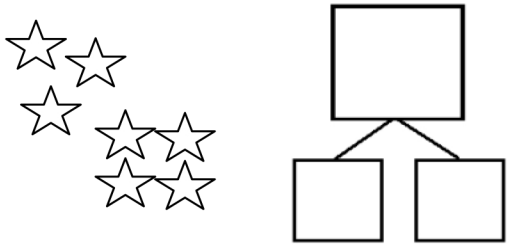

6.

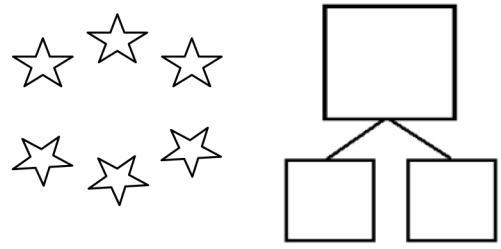

7.

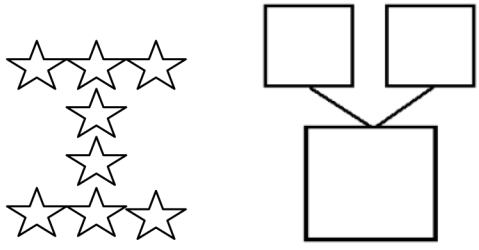

8.

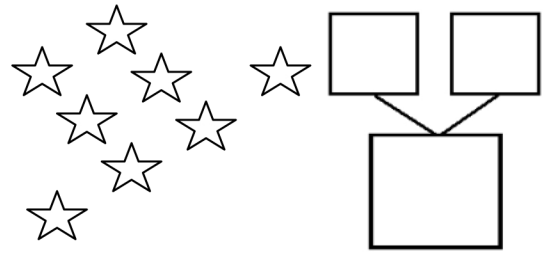

© 2014 Common Core, Inc. Some rights reserved. commoncore.org

This work is licensed under a Creative Commons Attribution-NonCommercial-ShareAlike 3.0 Unported License.

How many animals do you see? Write at least 2 different number bonds to show different ways to break apart the total.

9.

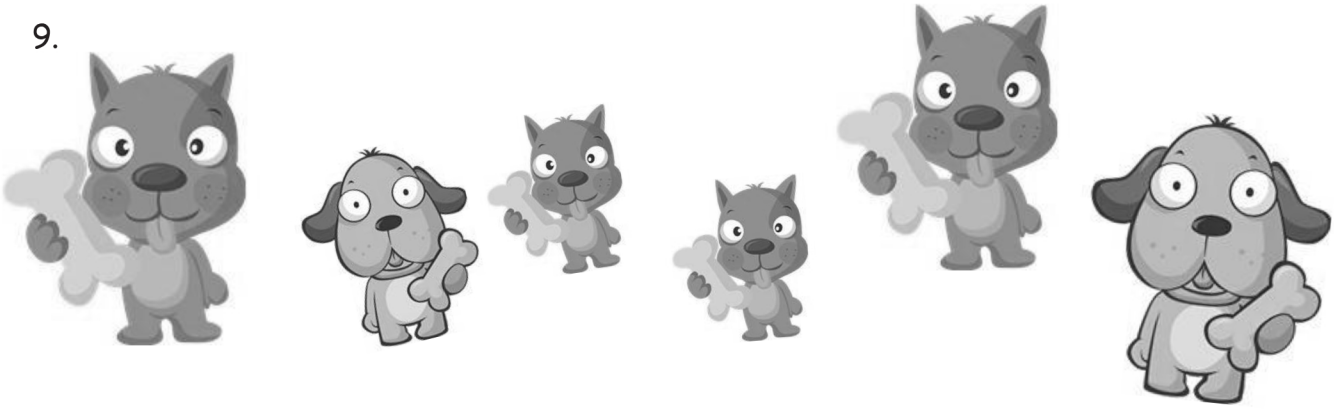

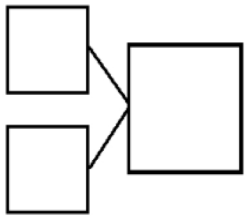

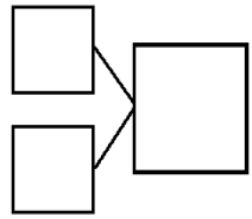

10.

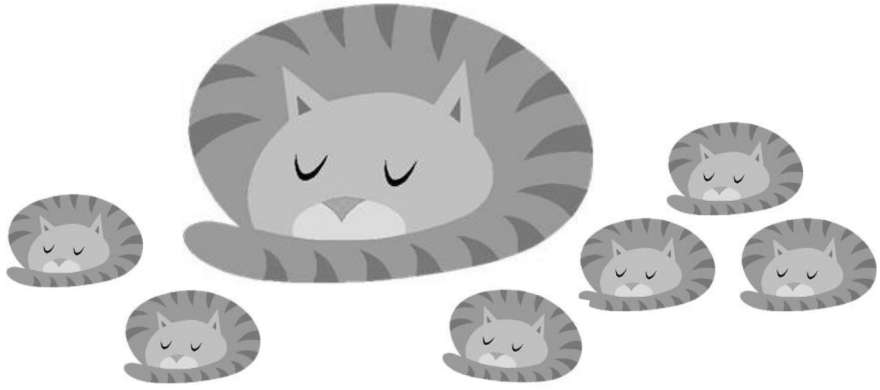

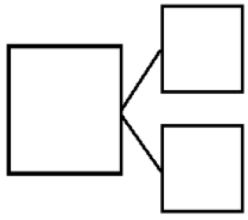

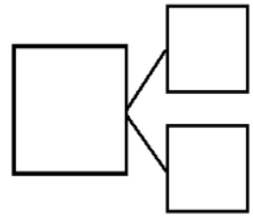

© 2014 Common Core, Inc. Some rights reserved. commoncore.org

This work is licensed under a Creative Commons Attribution-NonCommercial-ShareAlike 3.0 Unported License.

Answer Key

1. 6, parts will vary.
2. 7, parts will vary.
3. 9, parts will vary.
4. 8, parts will vary.
5. 7, parts will vary.
6. 6, parts will vary.
7. 8, parts will vary.
8. 8, parts will vary.
9. 6, parts will vary; 6, parts will vary.
10. 7, parts will vary; 7, parts will vary.

© 2014 Common Core, Inc. Some rights reserved. **commoncore.org**

This work is licensed under a
Creative Commons Attribution-NonCommercial-ShareAlike 3.0 Unported License.