Name _____ Date _____

1. Use your right angle template and straightedge to draw at least three sets of parallel lines in the space below.

2.

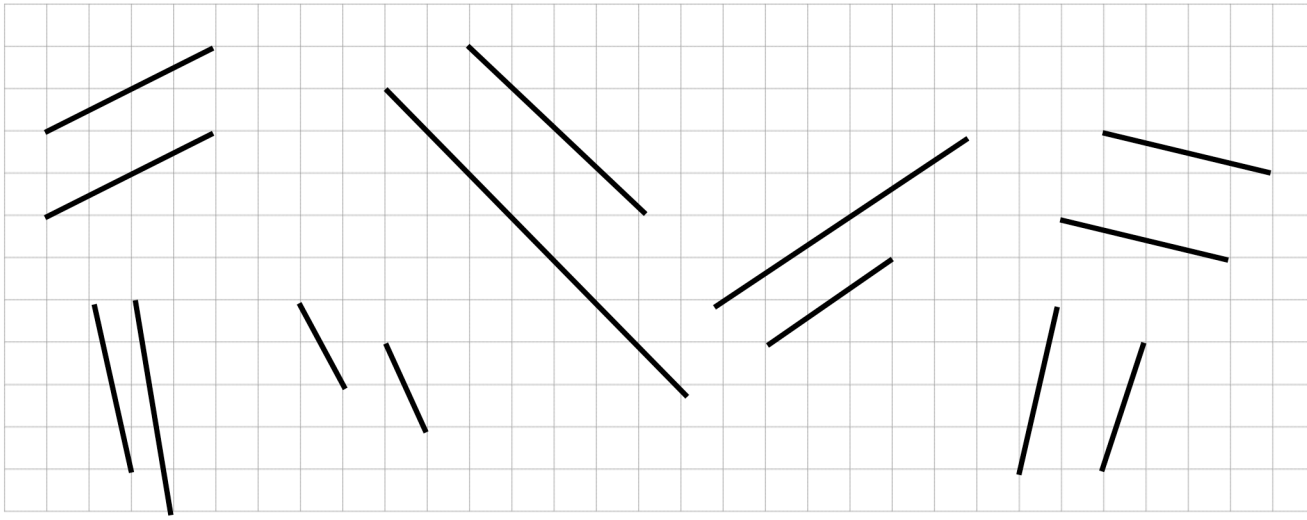

Circle the segments that are parallel.

© 2014 Common Core, Inc. Some rights reserved. **commoncore.org**

This work is licensed under a Creative Commons Attribution-NonCommercial-ShareAlike 3.0 Unported License.

3.

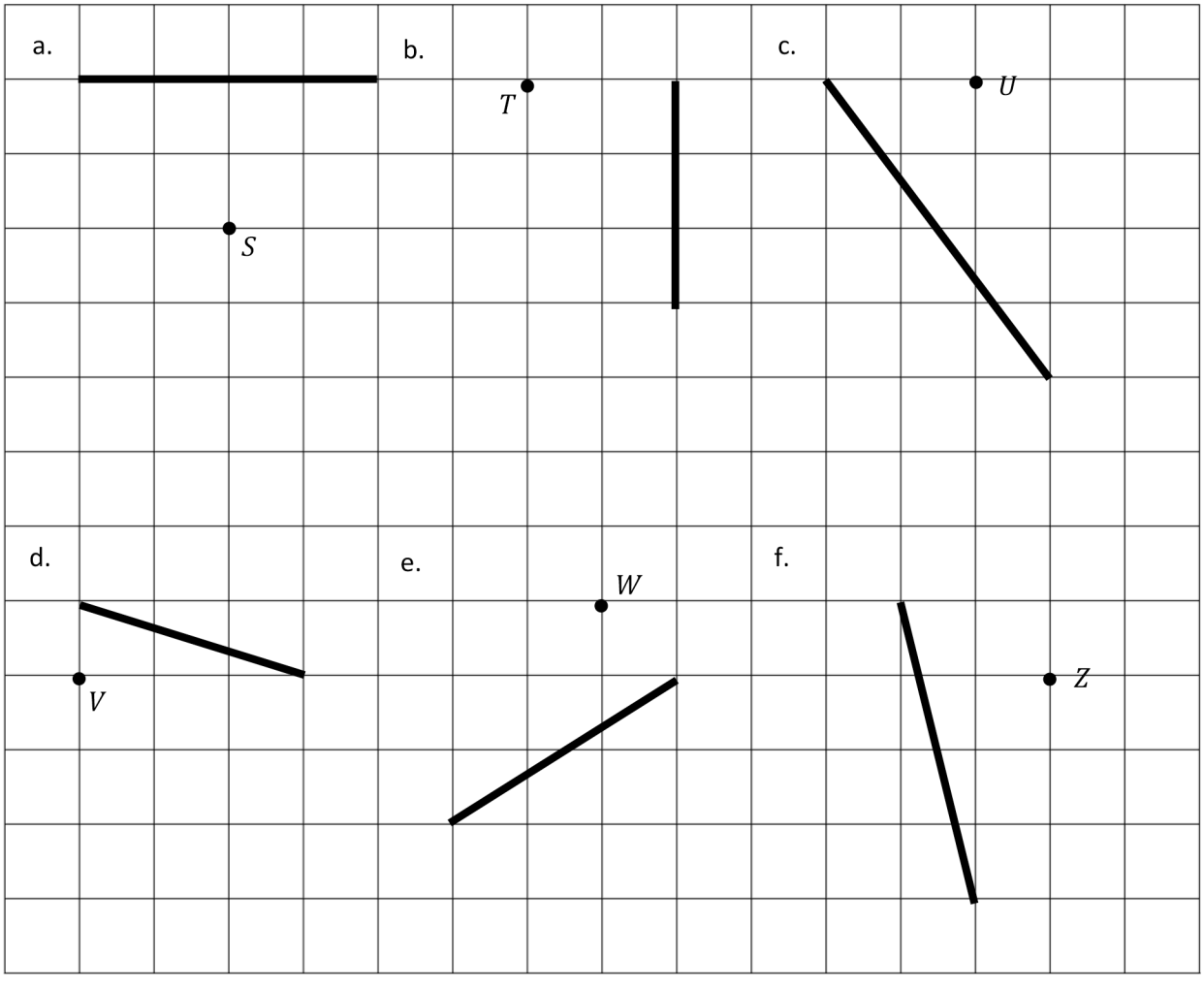

Use your straightedge to draw a segment parallel to each segment through the given point.

4.

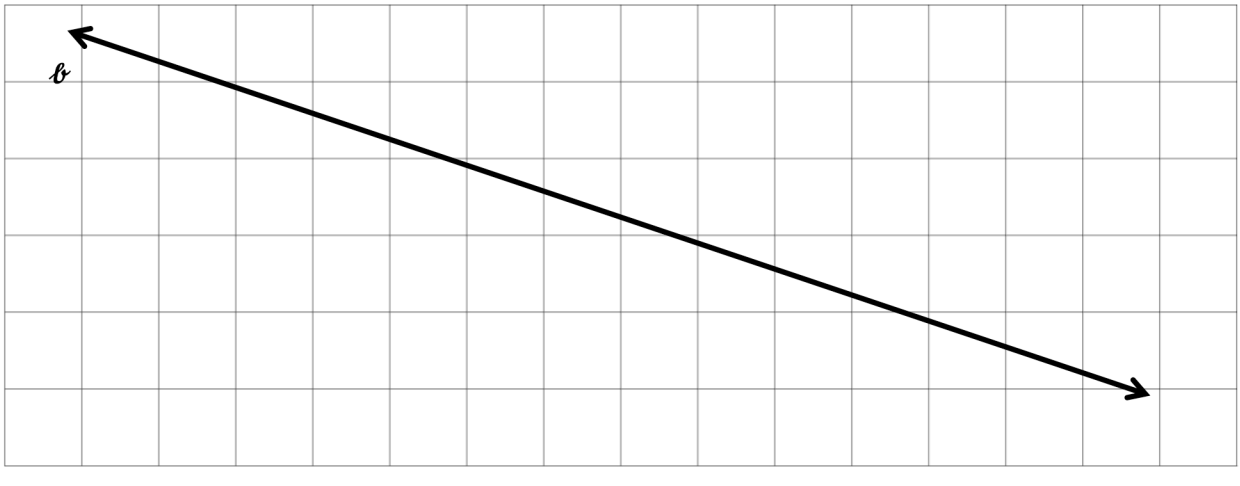

Draw 2 different lines parallel to line $\mathscr{b}$.

© 2014 Common Core, Inc. Some rights reserved. commoncore.org

This work is licensed under a Creative Commons Attribution-NonCommercial-ShareAlike 3.0 Unported License.

Answer Key

1. 4 sets of parallel lines drawn
2. Five sets of parallel segments circled
3. a. Parallel segment drawn through point S
   b. Parallel segment drawn through point T
   c. Parallel segment drawn through point U
   d. Parallel segment drawn through point V
   e. Parallel segment drawn through point W
   f. Parallel segment drawn through point Z
4. Parallel lines drawn

© 2014 Common Core, Inc. Some rights reserved. commoncore.org

This work is licensed under a
Creative Commons Attribution-NonCommercial-ShareAlike 3.0 Unported License.